Name:

Grades K-3

Video Tour of Wanapum Dam

What river is the dam on?

Where does the river start?

AANDCA

(Unscramble the letters)

Circle the correct number of turbines at Wanapum Dam:

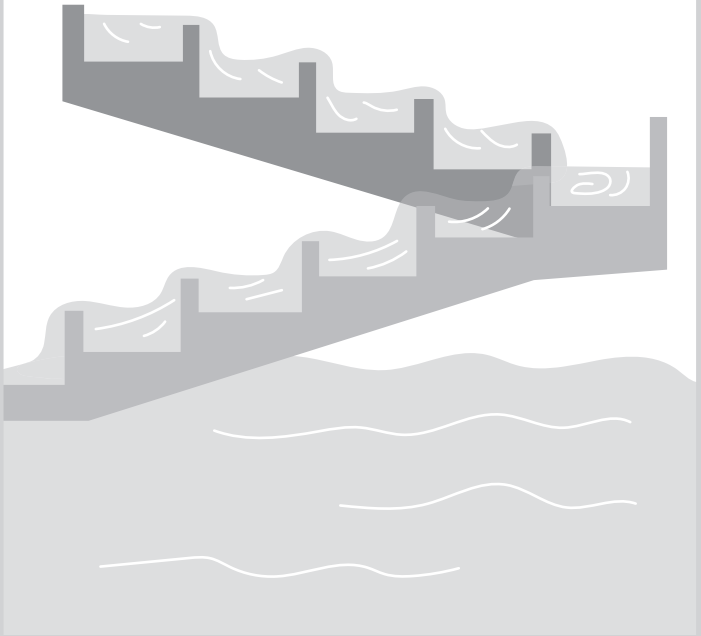

Draw big (adult) fish going up the fish ladder:

Draw little fish (juvenile) going down the slide (bypass):

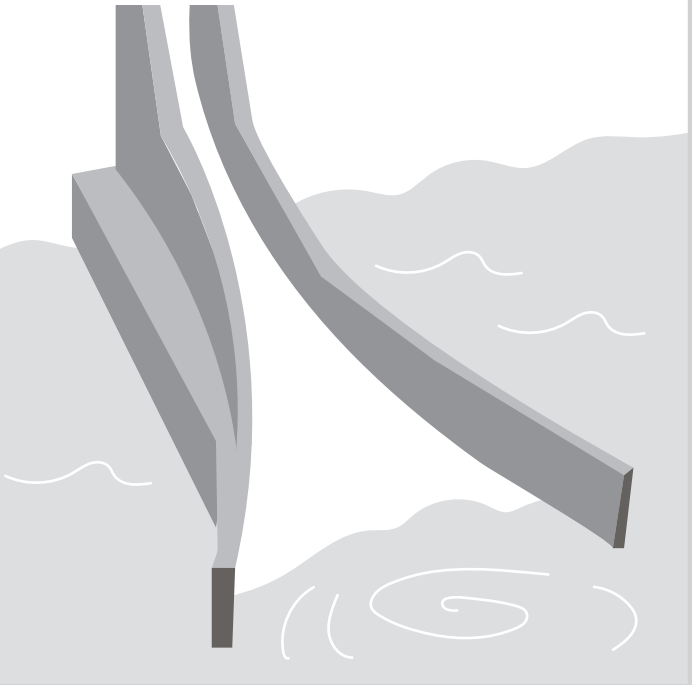

Color the salmon:

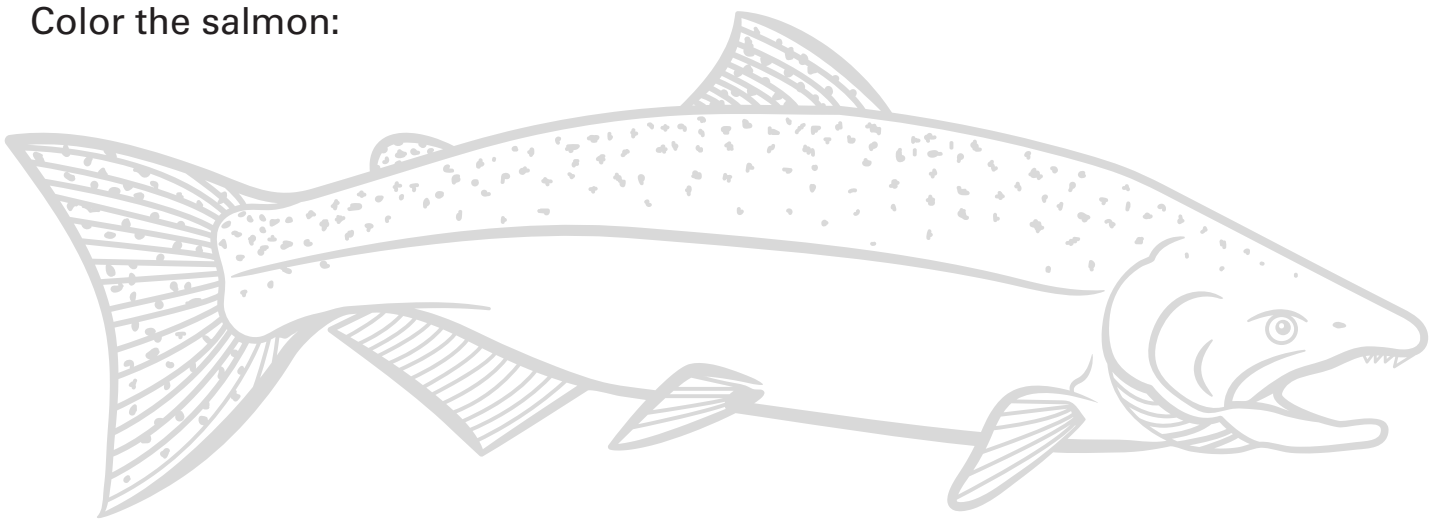

Can the electricity generated at Wanapum Dam be stored?

How many fish ladders are on Wanapum Dam?

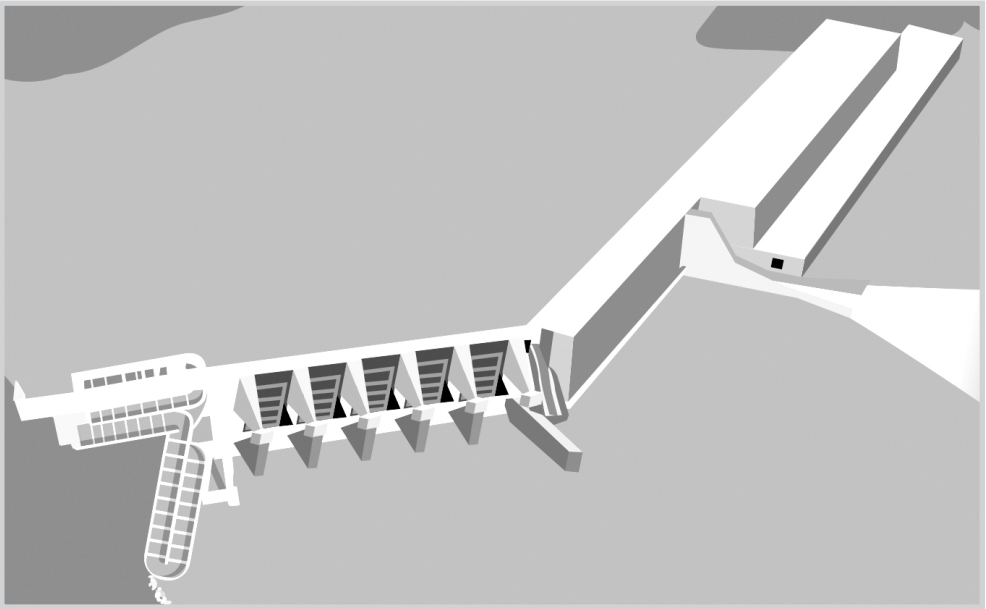

When are the dam spillways opened?

Draw lines between the word and its location on the dam:

Spillway

Fish ladder

Fish Bypass

Turbines